Caringbah High School

2013

Trial HSC Examination

Mathematics Extension 1

General Instructions

- Reading time – 5 minutes
- Working time – 2 hours
- Write using black or blue pen (Black pen is preferred)
- Board-approved calculators may be used
- A table of standard integrals is provided at the back of this paper
- In Questions 11–14, show relevant mathematical reasoning and/or calculations

Total marks – 70

Section I Pages 2 – 4

10 marks

- Attempt Questions 1–10
- Allow about 15 minutes for this section

Section II Pages 5 – 8

60 marks

- Attempt Questions 11–14
- Allow about 1 hour and 45 minutes for this section

Section I

10 marks
Attempt Questions 1–10
Allow about 15 minutes for this section
For Questions 1–10, use the multiple-choice answer sheet on page 9. Please detach this from the exam paper and submit with your answer booklets.

1

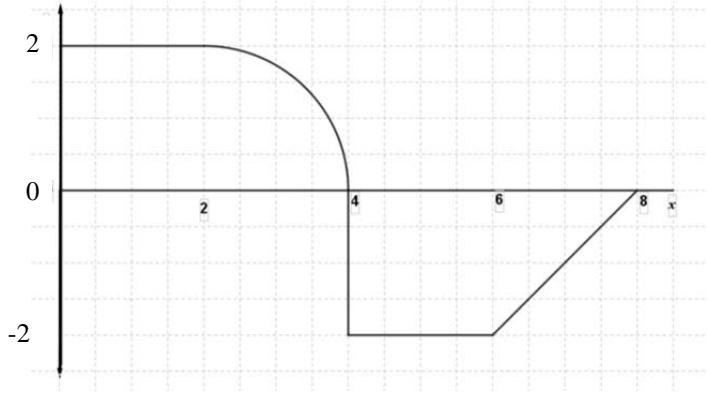

This is the graph of $y = f(x)$, $0 \leq x \leq 8$.

The value of $\int_0^8 f(x)dx$ is

A) $\frac{\pi}{4} - 2$

B) $\pi - 2$

C) $\frac{\pi}{4} + 10$

D) $10 + \pi$

2 Let $f(x) = 3cos^{-1}\left(\frac{x}{2}\right)$.
The domain of the function *f(x)* is given by

A) $-\frac{1}{3} \leq x \leq \frac{1}{3}$

B) $-\frac{1}{2} \leq x \leq \frac{1}{2}$

C) $-2 \leq x \leq 2$

D) $-3 \leq x \leq 3$

3 The point (3, -4) divides the interval AB externally in the ratio 3:2. If the coordinates of A are (6,5), then the coordinates of B are

A) (5, 2)

B) (8, 11)

C) (4, -1)

D) (1, -10)

4

$$\frac{d(tan^{-1}3x)}{dx} =$$

A) $\frac{3}{9+x^2}$

B) $\frac{1}{9+x^2}$

C) $\frac{1}{1+9x^2}$

D) $\frac{3}{1+9x^2}$

5 The variable point P $(5t, t^2)$ lies on a parabola. The Cartesian equation for this parabola is

A) $y = \frac{x^2}{4}$

B) $x^2 = 10y$

C) $y = 25x^2$

D) $x^2 = 25y$

6 α, β and γ are roots of the equation $x^3 - 3x^2 + 1 = 0$.

The value of $\alpha\beta + \alpha\gamma + \beta\gamma$ is

A) -1

B) 0

C) 1

D) 3

7 A particle undergoes SHM about the origin. Its displacement in cm is given by

$$x = 3\cos\left(2t + \frac{\pi}{3}\right).$$

The particle is at rest when

A) $x = -3$

B) $x = 0$

C) $t = \frac{\pi}{6}$

D) $t = 0$

8 $$\int \frac{-dx}{\sqrt{9-x^2}}$$

Which of the following may be a solution?

A) $\cos^{-1}\frac{x}{3}$

B) $\sin^{-1}\frac{x}{3}$

C) $\cos^{-1}3x$

D) $\sin^{-1}3x$

9 The vertical asymptote on the graph of $y = \frac{3x}{x-2}$ is

A) $x = 2$

B) $y = 0$

C) $x = 3$

D) $y = 3$

10 Given that $(2x - 3)$ is a factor of $P(x) = 2x^3 - 3x + c$, the value of c is

A) -45

B) $-2\frac{1}{4}$

C) $2\frac{1}{4}$

D) 45

Section II

60 marks
Attempt Questions 11–14
Allow about 1 hour and 45 minutes for this section

Answer each question in a SEPARATE writing booklet. Extra writing booklets are available.

In Questions 11–14, your responses should include relevant mathematical reasoning and/or calculations.

Question 11 (15 marks) Use a SEPARATE writing booklet.

a) Evaluate $\lim_{x\to\infty} \frac{3x+2}{5-x}$ **1**

b) Differentiate $\sin^{-1}(x^2)$, with respect to x. **2**

c) Sketch the graph of $y = 3\sin\left(\frac{x}{2}\right)$ in the domain $0 \le x \le 2\pi$. **2**

d) Using the substitution $u = 4 - x^3$, **3**

$$\text{Evaluate} \int_{-1}^{1} x^2\sqrt{4-x^3}\,dx$$

e) The line $y = 2x - 3$ intersects with the curve $y = 2x^3 - 15$ at the point $(2,1)$. Find the size of the angle between the line and the curve at the point of intersection. (Answer to nearest degree) **3**

f) Find all values for x that satisfy $\frac{5}{x-4} \le x$ **2**

g) The function $f(x) = x^2 - e^x$ has a root near $x = 3$. Use one application of Newton's method to find a better approximation. **2**

Question 12 (15 marks) Use a SEPARATE writing booklet.

a) Evaluate $\lim_{x \to 0} \frac{3x}{\sin 2x}$ **1**

b) Find the general solution to **2**

$$\sqrt{3}\ \tan x - 1 = 0$$

Answer as an exact value in radians.

c) A pendulum swings freely due to gravity and is friction free. When viewed from above, the end of the pendulum executes simple harmonic motion, with a period of π seconds and an amplitude of 1·2 m.

i) Explain why the acceleration, $\ddot{x}$, of the pendulum is given by $\ddot{x} = -4x$, where x is the position at any time, t. **1**

ii) Using part i), show that the maximum velocity of the end of the pendulum is $2 \cdot 4\ ms^{-1}$. **2**

d) i) $x^2 + 8x + 20$ can be expressed in the form $(x + a)^2 + b^2$. **2**

Find values for a and b.

ii) Hence or otherwise find **2**

$$\int \frac{1}{x^2 + 8x + 20}\, dx$$

e) A spherical beach ball is being inflated at a rate of 12 mm^3 per second. **2**

Calculate the rate that the radius is increasing when the surface area is 5 000 mm^2. (NB. $V = \frac{4}{3}\pi r^3$ and $S = 4\pi r^2$)

f) The half-life of a substance is the time taken for half of the substance to decay. The carbon isotope ^{14}C decays at a rate proportional to it mass. It has been shown that ^{14}C has a half-life of 5580 years. **3**

A fossil that was tested contained 40% of the ^{14}C it would have originally contained.

Estimate the age of the fossil.

Question 13 (15 marks) Use a SEPARATE writing booklet.

a) Solve, $\cos 2x = \sqrt{3}\cos x - 1$, for $0 \le \theta \le \frac{\pi}{2}$. **2**

b) i) Differentiate $x\sin^{-1}(x) + \sqrt{1-x^2}$ **2**

ii) Hence evaluate $\int_0^1 \sin^{-1} x \, dx$ **2**

c) The 2 points P $(2ap, ap^2)$ and Q $(2aq, aq^2)$ lie on the parabola $x^2 = 4ay$, with $a > 0$.

The chord PQ passes through the focus of the parabola.

i) Show that $pq = -1$. **1**

ii) The tangent at P has the equation $y = px - ap^2$ **2**

The tangents from P and Q intersect at T. Show that T lies on the directrix, $y = -a$.

d) Find all values of θ, $0 \le \theta \le \pi$ such that **3**

$\sqrt{2}\sin\theta + \cos\theta = 1$

e)

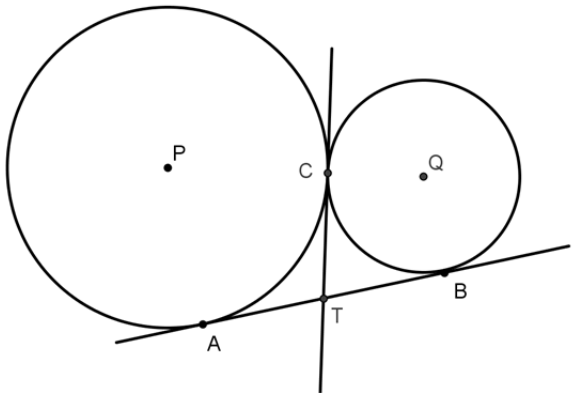

Two circles with centres P and Q touch externally at C and have a common tangent that touches at A and B, as shown. The common tangent at C meets AB in T.

i) Show that T is the midpoint of AB. **1**

ii) Show that C, T, A and P are concyclic. **2**

Question 14 (15 marks) Use a SEPARATE writing booklet.

a) Find $\int \sin^2 x \, dx$ **2**

b) Let $f(x) = \dfrac{1}{1 + x^3}$ for all x. **1**

Find an expression for the inverse function $f^{-1}(x)$, in terms of x.

c) i) Sketch the curve $y = \cos^{-1} x$ **1**

ii) The area between the curve $y = \cos^{-1} x$, the line $x = -1$ and the x-axis is rotated about the x-axis. Use Simpson's rule with 5 function values to approximate the volume of the solid formed. **3**

d) Prove by mathematical induction that **3**

$$7^{2n} - 3^{3n} \text{ is divisible by } 11, \text{for all integers } n \geq 1.$$

e) If an archer fires an arrow with a velocity of $50\ ms^{-1}$ at an angle of θ to the horizontal, it can be shown that the equations of motion are given by

$$x = 50t\cos\theta \quad \text{and} \quad y = \frac{-gt^2}{2} + 50t\sin\theta \quad (\text{do not prove this}).$$

i) Show the Cartesian equation for the flight of the arrow is given by **2**

$$y = x\tan\theta - \frac{gx^2}{5000}\sec^2\theta$$

ii)

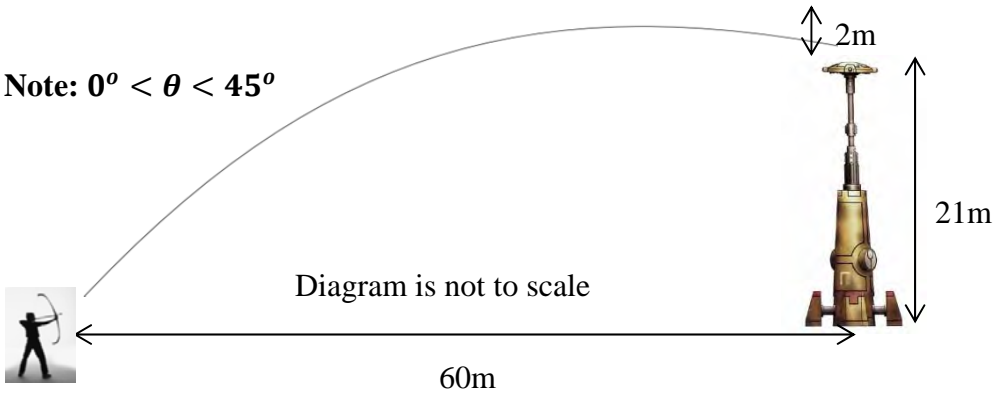

In the 1992 Olympic Games in Barcelona, paralympian Antonio Rebello lit the Olympic cauldron in a most unique manner. From a horizontal distance of 60 metres from the base of the cauldron he fired a lit arrow across the top of the cauldron. The top of the cauldron was 21 metres higher than him. He had to shoot the arrow to within 2 metres above the cauldron to ignite the rising gas.

Using $g = 10$, find the range of angles from the horizontal that Antonio Rebello could aim through to successfully light the Olympic flame. **3**

Note: $0^o < \theta < 45^o$

End of Examination

Name: _____

Multiple Choice Answer Sheet

Sample: 2 + 4 = (A) 2 (B) 6 (C) 8 (D) 9

A ○ B ● C ○ D ○

If you think you have made a mistake, put a cross through the incorrect answer and fill in the new answer.

A ● B ~~●~~ C ○ D ○

If you change your mind and have crossed out what you consider to be the correct answer, then indicate the correct answer by writing the word **correct** and drawing an arrow as follows.

correct

A ~~●~~ B ~~●~~ C ○ D ○

1)	A ○	B ○	C ○	D ○
2)	A ○	B ○	C ○	D ○
3)	A ○	B ○	C ○	D ○
4)	A ○	B ○	C ○	D ○
5)	A ○	B ○	C ○	D ○
6)	A ○	B ○	C ○	D ○
7)	A ○	B ○	C ○	D ○
8)	A ○	B ○	C ○	D ○
9)	A ○	B ○	C ○	D ○
10)	A ○	B ○	C ○	D ○

STANDARD INTEGRALS

$$\int x^n\,dx = \frac{1}{n+1}x^{n+1}, \quad n \neq -1; \quad x \neq 0, \text{ if } n < 0$$

$$\int \frac{1}{x}dx = \ln x, \quad x > 0$$

$$\int e^{ax}\,dx = \frac{1}{a}e^{ax}, \quad a \neq 0$$

$$\int \cos ax\,dx = \frac{1}{a}\sin ax, \quad a \neq 0$$

$$\int \sin ax\,dx = -\frac{1}{a}\cos ax, \quad a \neq 0$$

$$\int \sec^2 ax\,dx = \frac{1}{a}\tan ax, \quad a \neq 0$$

$$\int \sec ax\,\tan ax\,dx = \frac{1}{a}\sec ax, \quad a \neq 0$$

$$\int \frac{1}{a^2+x^2}dx = \frac{1}{a}\tan^{-1}\frac{x}{a}, \quad a \neq 0$$

$$\int \frac{1}{\sqrt{a^2-x^2}}dx = \sin^{-1}\frac{x}{a}, \quad a > 0, \quad -a < x < a$$

$$\int \frac{1}{\sqrt{x^2-a^2}}dx = \ln\left(x+\sqrt{x^2-a^2}\right), \quad x > a > 0$$

$$\int \frac{1}{\sqrt{x^2+a^2}}dx = \ln\left(x+\sqrt{x^2+a^2}\right)$$

NOTE : $\ln x = \log_e x, \quad x > 0$

013 CHS Maths Ext 1 Trial HSC

Section 1

1) B 2) C 3) A 4) D 5) D
6) B 7) A 8) A 9) A 10) C

Section 2

Question 11

a) -3

b) $\dfrac{2x}{\sqrt{1-x^4}}$

c)

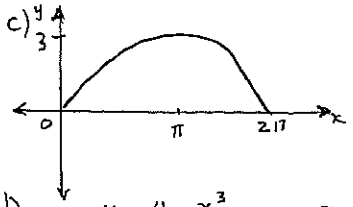

d) $u = 4 - x^3$ $\quad x=1 \quad u=3$

$du = -3x^2\,dx$ $\quad x=-1 \quad u=5$

$$\int_{-1}^{1} x^2\sqrt{4-x^3}\,dx = \int_5^3 \sqrt{u}\cdot\frac{-du}{3}$$
$$= -\frac{1}{3}\int_5^3 u^{\frac{1}{2}}\,du$$
$$= -\frac{1}{3}\left[\frac{2}{3}u^{\frac{3}{2}}\right]_5^3$$
$$= -\frac{2}{9}\left[\sqrt{3^3}-\sqrt{5^3}\right]$$
$$= \frac{2}{9}\left[5\sqrt{5}-3\sqrt{3}\right]$$

e) $y = 2x^3 - 15$

$y' = 6x^2$

$x = 2 \quad m_1 = 24 \qquad y = 2x - 3 \quad m_2 = 2$

$$\tan\theta = \frac{24-2}{1+24\times 2}$$
$$= \frac{22}{49}$$
$$\therefore \theta = 24^\circ$$

f)

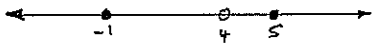

critical values

$x = 4 \qquad x^2 - 4x = 5$

$x = 5,\ x = -1$

test $x=-2$ F

$x=0$ T

$x=4\frac{1}{2}$ F

$x=6$ T

$\therefore -1 \le x < 4$ or $x \ge 5$

g) $f(x) = x^2 - e^x \qquad f(3) = 9 - e^3$

$f'(x) = 2x - e^x \qquad f'(3) = 6 - e^3$

$$x_2 = 3 - \frac{(9-e^3)}{(6-e^3)}$$
$$\doteqdot 2.21 \text{ (3 sig figs)}$$

Question 12

a) $\frac{3}{2}$

b) $\tan x = \frac{1}{\sqrt{3}}$ $\quad$ acute $x = \frac{\pi}{6}$

$x = n\pi + \frac{\pi}{6} \qquad n = 0, \pm 1, \pm 2, \ldots$

c) i) $\ddot{x} = -n^2 x$ defines SHM. $T = \frac{2\pi}{n}$

$T = \pi$ then $n = 2$ so $\ddot{x} = -4x$.

ii) $v^2 = n^2(a^2 - x^2) \qquad n = 2,\ a = 1.2$

max v when $x = 0$ $\therefore V = na$

$= 2.4\ ms^{-1}$

d) i) $x^2 + 8x + 20 = x^2 + 8x + 16 + 4$

$= (x+4)^2 + 4$

$a = 4 \quad b = \pm 2$

ii) $\displaystyle\int \frac{1}{(x+4)^2+4}\,dx = \frac{1}{2}\tan^{-1}\left(\frac{x+4}{2}\right) + c$

e) $V = \frac{4}{3}\pi r^3$

$\frac{dV}{dr} = 4\pi r^2 \qquad \frac{dV}{dt} = 12\ mm^3/s$

$$\frac{dr}{dt} = \frac{dr}{dV}\times\frac{dV}{dt}$$
$$= \frac{1}{4\pi r^2}\times 12 \qquad \text{but } 4\pi r^2 = 5000$$
$$= \frac{12}{5000}$$
$$= \frac{3}{1250}\ mm/s \qquad (2.4\times 10^{-3}\ mm\,s^{-1})$$

f) $M = M_0 e^{-kt}$

$\frac{1}{2}M_0 = M_0 e^{-5580k}$

$$k = \frac{-\ln(\frac{1}{2})}{5580} \qquad (k \doteqdot 1.2422)$$

$0.4M_0 = M_0 e^{-kt}$

$$t = \frac{-\ln(0.4)}{k}$$
$$= 7376 \text{ years}$$

Question 13

a) $\cos 2x = 2\cos^2 x - 1$

so $2\cos^2 x - 1 = \sqrt{3}\cos x - 1$

$2\cos^2 x - \sqrt{3}\cos x = 0$

$\cos x(2\cos x - \sqrt{3}) = 0$

$\cos x = 0$ or $\cos x = \frac{\sqrt{3}}{2}$

$x = \frac{\pi}{2}$ or $x = \frac{\pi}{6}$

b) i) let $y = x\sin^{-1}x + (1-x^2)^{\frac{1}{2}}$

$y' = x \times \frac{1}{\sqrt{1-x^2}} + \sin^{-1}x + \frac{1}{2}(1-x^2)^{-\frac{1}{2}}\times -2x$

$= \sin^{-1}x$

ii) $\displaystyle\int_0^1 \sin^{-1}x\,dx = \left[x\sin^{-1}x + \sqrt{(1-x^2)}\right]_0^1$

$= \left[(\sin^{-1}(1) + \sqrt{1-1}) - 0 + \sqrt{1-0}\right]$

$= \frac{\pi}{2} - 1$

c) focus $S(0, a)$

need $m_{PS} = m_{QS}$ as $\dfrac{ap^2 - a}{2ap} = \dfrac{aq^2 - a}{2aq}$

$\dfrac{p^2-1}{p} = \dfrac{q^2-1}{q}$

$p^2q - q = pq^2 - p$

$p^2q - pq^2 = q - p$

$pq(p-q) = -(p-q)$

$pq = -1$

ii) $y = px - ap^2 \qquad y = qx - aq^2$

$x = \dfrac{y + ap^2}{p} \qquad x = \dfrac{y + aq^2}{q}$

$\therefore \dfrac{y + ap^2}{p} = \dfrac{y + aq^2}{q}$

$qy + ap^2q = py + apq^2$ as $pq = -1$

$qy - ap = py - qa$

$qy - py = ap - aq$

$y(q-p) = -a(q-p)$

$y = -a$

d)

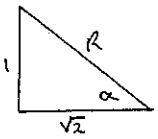

$\sqrt{2}\sin\theta + \cos\theta = R\sin(\theta + \alpha)$

$R\cos\alpha = \sqrt{2} \qquad R\sin\theta = 1$

$R = \sqrt{3}$

$\tan\alpha = \frac{1}{\sqrt{2}}$

$\alpha = 0.615$

so $\sqrt{3}\sin(\theta + 0.615) = 1$

$\theta + 0.615 = \sin^{-1}\left(\frac{1}{\sqrt{3}}\right)$

$\theta = 0.615 - 0.615$ or $\theta = (\pi - 0.615) - 0.$

as $0 \le \theta \le 2\pi$ $\quad \theta = 0,\ 1.911$

e) i) $AT = CT$ and $BT = CT$ (tangents from poin

$\therefore AT = BT \Rightarrow T$ is midpoint of AB

ii) join PA and CA

$\angle PAT = \angle PCT = 90^\circ$ (radius $\perp$ tangent)

$\therefore \angle PAT + \angle PCT = 180^\circ$

$\therefore C, T, A$ and P are concyclic. (opp angles supp.

Question 14

a) $\displaystyle\int \sin^2 x\,dx = \frac{1}{2}\int 1 - \cos 2x\,dx$

$= \frac{1}{2}\left[x - \frac{1}{2}\sin 2x\right] + c$

$= \frac{x}{2} - \frac{1}{4}\sin 2x + c$

b) $y = \dfrac{1}{1+x^3}$ $\quad$ inverse $x = \dfrac{1}{1+y^3}$

$1 + y^3 = \frac{1}{x}$

$y^3 = \frac{1}{x} - 1$

$y = \sqrt[3]{\frac{1-x}{x}}$

c) i)

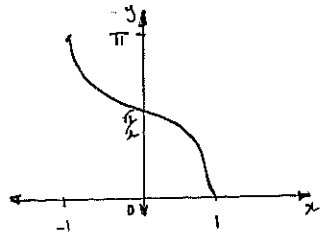

ii) $V = \pi \int_{-1}^{1} [\cos^{-1} x]^2 \, dx$

x	-1	$-\frac{1}{2}$	0	$\frac{1}{2}$	1
y^2	π^2	$\frac{4\pi^2}{9}$	$\frac{\pi^2}{4}$	$\frac{\pi^2}{9}$	0

$h = \frac{1}{2}$

$\frac{h}{3} = \frac{1}{6}$

$$V \doteqdot \frac{\pi}{6}\left[\left(\pi^2 + \frac{\pi^2}{4} + 4 \times \frac{4\pi^2}{9}\right) + \left(\frac{\pi^2}{4} + 0 + 4 \times \frac{\pi^2}{9}\right)\right]$$

$$= \frac{67\pi^3}{108} \quad (19.24)$$

d) $n = 1$ $\quad 7^2 - 3^3 = 22$ $\quad \therefore$ true for $n = 1$

Assume true for $n = k$

$$7^{2k} - 3^{3k} = 11M$$

Prove true for $n = k+1$

$$7^{2k+2} - 3^{3k+3} = 7^2\left[7^{2k} - 3^{3k}\right] + 7^2 \times 3^{3k} - 3^{3k+3}$$

$$= 7^2 \times 11M + 3^{3k}(7^2 - 3^3)$$

$$= 11(49M + 2 \times 3^k)$$

$\therefore$ If true for $n = k$, then also true for $n = k+1$.

As it is true for $n = 1$ then by mathematical induction it is true for all $n = 1, 2, 3, \ldots$

e) $x = 50t\cos\theta$

$$t = \frac{x}{50\cos\theta}$$

$$y = -\frac{g}{2}\left(\frac{x}{50\cos\theta}\right)^2 + 50\left(\frac{x}{50\cos\theta}\right)\sin\theta$$

$$= \frac{-gx^2}{5000}\sec^2\theta + x\tan\theta$$

ii) When $x = 60$ $\quad 21 \le y \le 23$

$$23 = 60\tan\theta - \frac{10 \times 60^2}{5000}\left(1 + \tan^2\theta\right)$$

$$\frac{36}{5}\tan^2\theta - 60\tan\theta + \left(23 + \frac{36}{5}\right) = 0$$

$A = \frac{36}{5}$ $\quad B = -60$ $\quad C = \left(23 + \frac{36}{5}\right)$

$$\tan\theta = \frac{-B \pm \sqrt{B^2 - 4AC}}{2A}$$

as $\theta < 45$

$\tan\theta = 0.5381$

$\underline{\theta = 28.3^\circ}$ $\quad (28^\circ 17')$

using $C = \left(21 + \frac{36}{5}\right)$

$\tan\theta = \frac{1}{2}$

$\underline{\theta = 26.6^\circ}$ $\quad (26^\circ 34')$

$\therefore$ Angle must be between 26.6° and 28.3°